ROBOTS
counting game

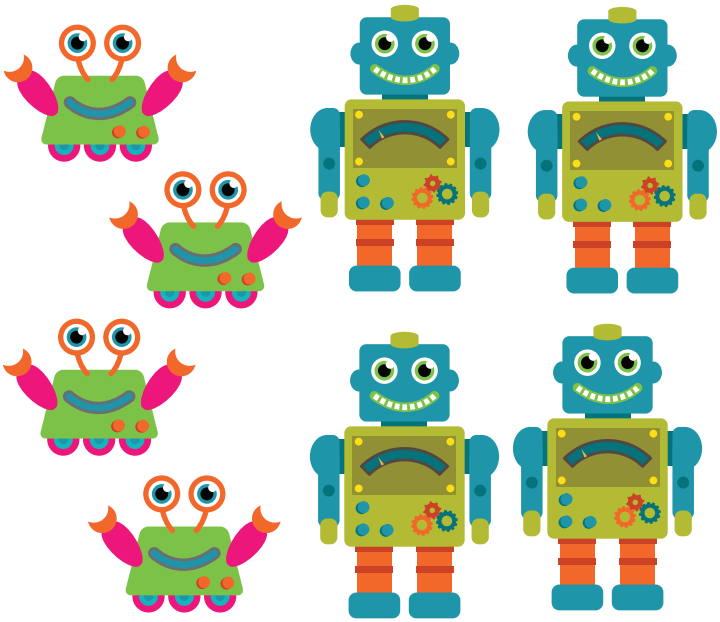

☐ + ☐ = ☐

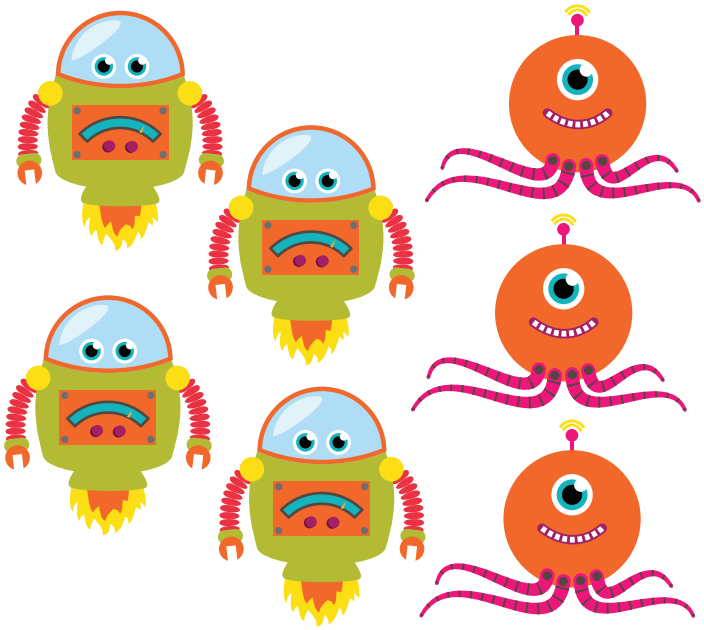

☐ + ☐ = ☐

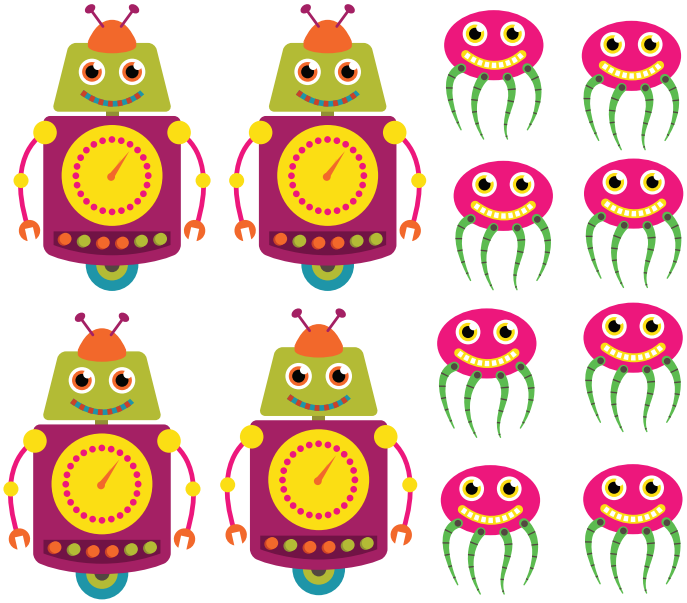

☐ + ☐ = ☐

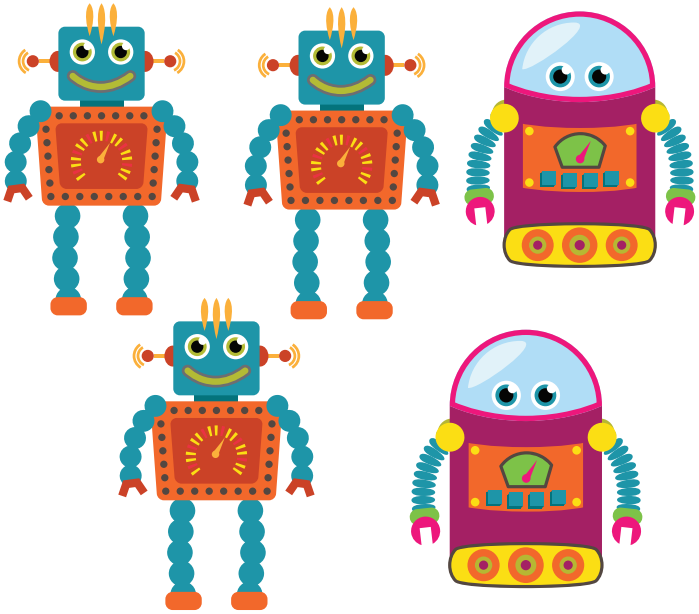

☐ + ☐ = ☐

© SARAH TITUS, LLC. ALL RIGHTS RESERVED.